NCERT SOLUTIONS

CLASS - 8TH

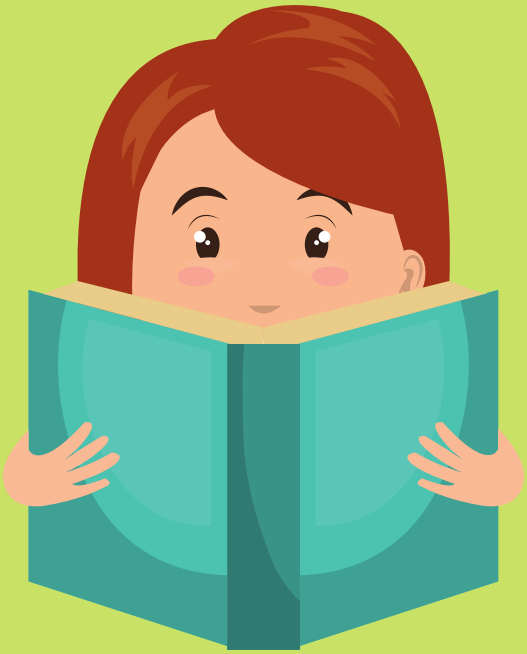

aglasem.com

Class : 8th
Subject : Science
Chapter : 17
Chapter Name : STARS AND THE SOLAR SYSTEM

Q1 Which of the following is NOT a member of the solar system?
(a) An asteroid
(b) A satellite
(c) A constellation
(d) A comet

Answer. (c) Constellation
A constellation is not a member of the solar system. Constellations are groups of stars that form recognisable shapes.

Page : 234 , Block name : Exercise

Q2 Which of the following is NOT a planet of the sun?
(a) Sirius
(b) Mercury
(c) Saturn
(d) Earth

Answer. (a) Sirius
Sirius is a star and not a planet of the sun.

Page : 234 , Block name : Exercise

Q3 Phases of the moon occur because
(a) we can see only that part of the moon which reflects light towards us.
(b) our distance from the moon keeps changing.
(c) the shadow of the Earth covers only a part of the moon's surface.
(d) the thickness of the moon's atmosphere is not constant.

Answer. (a) Phases of the moon occur because we can see only that part of the moon which reflects light towards us.
Moon does not produce its own light. We are able to see the moon because the sunlight falling on it gets reflected towards us. Thus, we see only that part of the moon from which the light of the sun gets reflected towards us.

aglasem.com

Page : 235 , Block name : Exercise

Q4 Fill in the blanks.
(a) The planet which is farthest from the Sun is _____ .
(b) The planet which appears reddish in colour is _____ .
(c) A group of stars that appear to form a pattern in the sky is known as a _____ .
(d) A celestial body that revolves around a planet is known as _____.
(e) Shooting stars are actually not _____.
(f) Asteroids are found between the orbits of _____ and _____

Answer. (a) The planet which is farthest from the sun is __Neptune__.
(b) The planet which appears reddish in colour is __Mars__.
(c) A group of stars that appear to form a pattern in the sky is known as a __constellation__.
(d) A celestial body that revolves around a planet is known as a satellite_.
(e) Shooting stars are actually not stars __.
(Shooting stars are not stars, they are meteors)
(f) Asteroids are found between the orbits of __Mars __ and __Jupiter.
(Asteroids occupy a large gap between the orbits of Mars and Jupiter)

Page : 235 , Block name : Exercise

Q5 Mark the following statements as true (T) or false (F).
(a) Pole star is a member of the solar system. ( )
(b) Mercury is the smallest planet of the solar system. ( )
(c) Uranus is the farthest planet in the solar system. ( )
(d) INSAT is an artificial satellite. ( )
(e) There are nine planets in the solar system. ( )
(f) Constellation Orion can be seen only with a telescope. ( )

Answer. (a) False
Stars are not a member of the solar system. The sun and the celestial bodies revolving around it form the solar system.
(b) True
Mercury is the smallest planet of the solar system.
(c) False
Neptune is the farthest planet in the solar system.
(d) True
INSAT is an artificial satellite.
(e) False

aglasem.com

There are eight planets in the solar system.
They are Mercury, Venus, Earth, Mars, Jupiter, Saturn, Uranus and Neptune.
(f) False
Constellation Orion can be seen during winters around late evenings. It is one of the most magnificent constellations in the sky, visible to the naked eyes.

Page : 235 , Block name : Exercise

Q6 Match items in column A with one or more items in column B.

A	B
(i) Inner planets	(a) Saturn
(ii) Outer planetstellation	(b) Pole star
(iii) Constellation	(c) Great Bear
(iv) Satellite of the Earth	(d) Moon
	(e) Earth
	(f) Orion
	(g) Mars

Answer. (a) - (ii)
(b) - (iii), (vi)
(c) - (i), (v), (vii)
(d) - (iv)

Page : 235 , Block name : Exercise

Q7 In which part of the sky can you find Venus if it is visible as an evening star?

Answer. Venus appears in the western sky after sunset and is called the evening star.

Page : 235 , Block name : Exercise

Q8 Name the largest planet of the solar system.

Answer. The largest planet of the solar system is Jupiter.

Page : 235 , Block name : Exercise

Q9

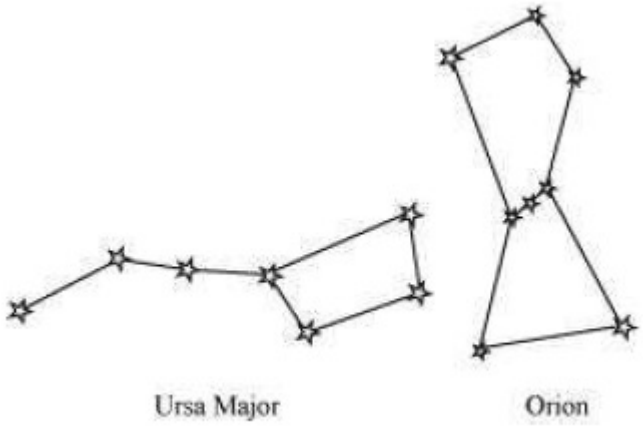

What is a constellation? Name any two constellations.

Answer. A constellation is a group of stars that form a recognisable pattern in the sky.
The two well known constellations are Ursa Major and Orion.

aglasem.com

Page : 235 , Block name : Exercise

Q10 Draw sketches to show the relative positions of prominent stars in (a) Ursa Major and (b) Orion

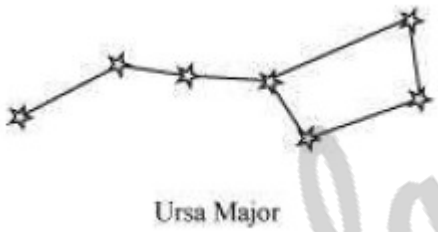

Answer. (a) Ursa Major appears like a big dipper. There are three bright stars in the handle and four stars in the bowl of the dipper (as shown in the given figure).

(b)

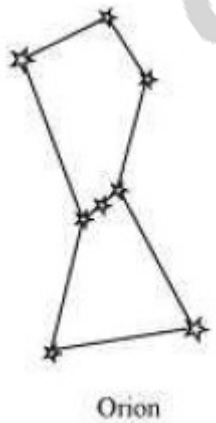

Orion appears like a hunter. Three bright stars appear in the belt, while five bright stars are arranged in the form of a quadrilateral (as shown in the given figure).

Page : 235 , Block name : Exercise

aglasem.com

Q11 Name two objects other than planets which are members of the solar system.

Answer. (i) Asteroids
A collection of a large number of small objects, gases and dust are revolving around the sun. They occupy a large gap between the orbits of Mars and Jupiter. However, these are not planets. These celestial objects are known as asteroids.
(ii) Meteors
Meteors are small celestial objects that are seen as bright streaks of light in the sky. They brunt out on entering the Earth's atmosphere because of the heat produced by friction. This results in bright streaks in the sky. They are not planets.

Page : 235 , Block name : Exercise

Q12.

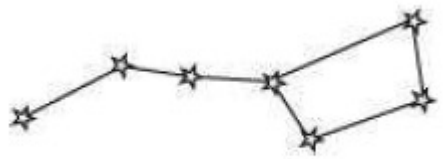

Explain how you can locate the Pole Star with the help of Ursa Major.

Answer. In order to locate the Pole star in the sky, first of all Ursa Major or Big Dipper constellation must be located. The bowl of the Big Dipper consists of four bright stars (as shown in the given figure).

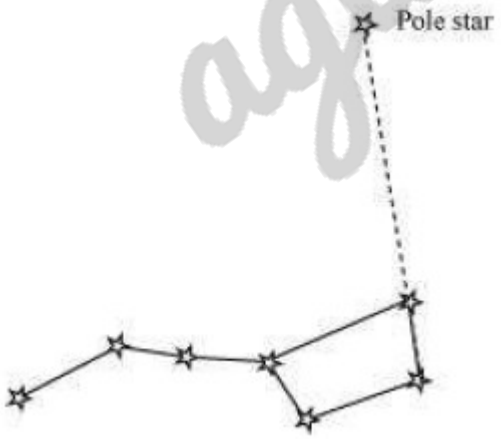

Consider two stars at the end of this bowl. Now, draw an imaginary straight line towards the Northern direction connecting these two stars (as shown in the given figure).

This imaginary line meets a star called the Pole Star. The length of the imaginary line from the bowl is about five times the distance between the two stars of the bowl.

Page : 235 , Block name : Exercise

Q13. Do all the stars in the sky move? Explain.

aglasem.com

Answer. No. The Earth rotates from West to East on its axis. Hence, all stars in the sky (except the Pole star) appear to move from East to West. With reference to the Earth, the Pole star does not appear to move in the sky because it is located above the axis of rotation of the Earth in the north direction. It appears to remain stationary at a point in the sky.

Page : 235 , Block name : Exercise

Q14. Why is the distance between stars expressed in light years? What do you understand by the statement that a star is eight light years away from the Earth?

Answer. The distance of the stars from the Earth and the distance between the stars are very large. It is inconvenient to express these distances in kilometer (km). Thus, these large distances are expressed in light years. One light year is the distance travelled by light in one year. One light year is equal to 9.46 × 1012 km.
A star is located eight light years away from the Earth. This means that the distance between the star and the Earth is equivalent to the distance travelled by light in eight years, i.e., a star is located 8 × (9.46 × 1012) = 7.6 × 1013 km away from the Earth.

Page : 235 , Block name : Exercise

Q15 The radius of Jupiter is 11 times the radius of the Earth. Calculate the ratio of the volumes of Jupiter and the Earth. How many Earths can Jupiter accommodate?

Answer. Earth and Jupiter can be considered as two spheres with radii R and R' respectively. Given that the radius of Jupiter is 11 times the radius of the Earth.

aglasem.com

Thus, $R' = 11\ R$

Volume of a sphere of radius r is given as $= \frac{4}{3}\pi r^3$

Volume of the Earth $= \frac{4}{3}\pi R^3$

And, volume of Jupiter $= \frac{4}{3}\pi(R')^3 = \frac{4}{3}\pi(11R)^3 = 1331\left(\frac{4}{3}\pi R^3\right)$

The ratio of the volumes of Jupiter and Earth

$$= \frac{\text{Volume of Jupiter}}{\text{Volume of Earth}}$$

$$= \frac{1331\left(\frac{4}{3}\pi R^3\right)}{\frac{4}{3}\pi R^3} = 1331$$

Hence, this ratio suggests that Jupiter can accommodate 1331 number of Earths within it.

Page : 236 , Block name : Exercise

Q16

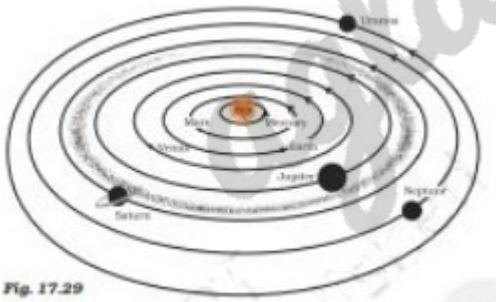

Fig. 17.29

Boojho made the following sketch (Fig. 17.29) of the solar system. Is the sketch correct? If not, correct it.

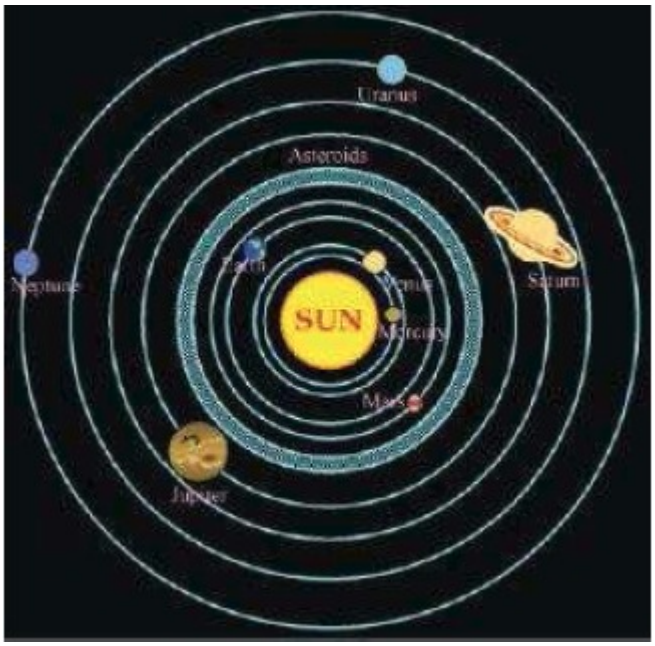

Answer. Planets of the solar system in sequence of their distances from the sun are: Mercury, Venus, Earth, Mars, Jupiter, Saturn, Uranus, and Neptune. Therefore, Boojho's sketch of the solar system is not correct because he has interchanged the positions of Mars and Venus and also the positions of Uranus and Neptune. Also, he has shown the Asteroid belt in the gap between the orbits of Jupiter and Saturn. This is not correct. The asteroid belt is located between the orbits of Mars and Jupiter. The correct sketch of the solar system is shown in the given figure.

Page : 236 , Block name : Exercise

aglasem.com